FIGURES FOR SOLUTIONS TO ADDITIONAL EXERCISES, SET A

These exercises are posted in the file http://math.ucr.edu/~res/math133/update05w09.pdf.

A 1.

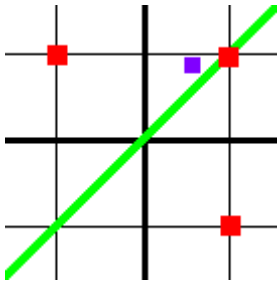

The points **A, B, C** are marked in red, and the points whose barycentric coordinates are to be found are marked in green or purple.

A 2.

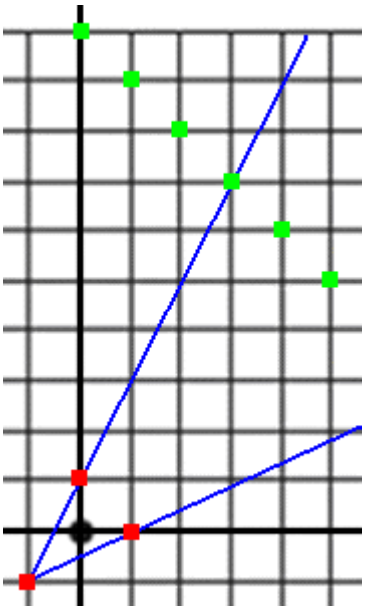

The points **A, B, C** are marked in red, and the points whose barycentric coordinates are to be found are marked in green.

A 3.

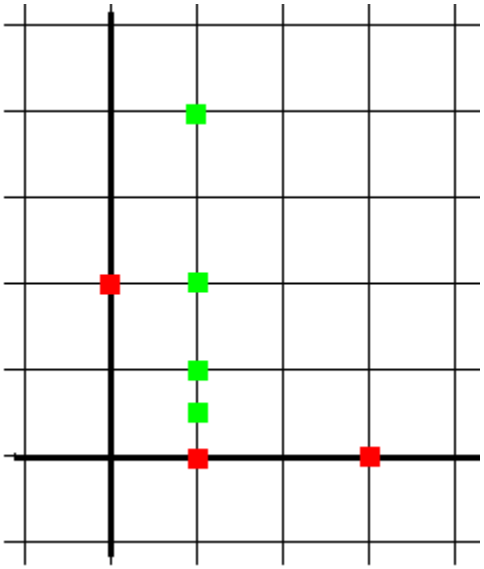

The points **A, B, C** are marked in red**,** and the points whose barycentric coordinates are to be found are marked in green**.**